わりざんの筆算（ひっさん）　学習プリント　　氏名（　　）

つぎのわりざんを筆算で計算しなさい。

①20÷4＝

②80÷5＝

③19÷2＝

④61÷3＝

⑤92÷2＝

⑥92÷8＝

⑦40÷4＝

⑧125÷5＝

⑨126÷3＝