わりざんの筆算（ひっさん）　学習プリント④　　氏名（　　）

つぎのわりざんを筆算で計算しなさい。

①28÷7＝

②11÷1＝

③19÷5＝

④29÷2＝

⑤81÷3＝

⑥99÷4＝

⑦10÷0＝

⑧255÷5＝

⑨166÷6＝